SHREE VASISHTHA VIDHYALAYA

Sst Worksheet 2023-2024

Name: Priya Std: II - _____

Roll No. _____ Worksheet No: - PA-03-07 Date:- _____

Q-1 Tick the correct option:

1) Gandhi Jayanti is celebrated on _____

a) 2nd October b) 2nd September c) 5th October

2) India got independence on _____

a) 18th August b) 15th August c) 21st August

3) On 26th January 1950 our _____ came into force.

a) National Anthem b) Constitution c) National song

4) _____ is known as the father of the nation.

a) Jawaharlal Nehru b) Mahatma Gandhi c) Dr APJ Abdul Kalam

5) India has _____ states.

a) 25 b) 26 c) 28

6) _____ is the capital of India.

a) Mumbai b) New Delhi c) Kolkata

Q-2 Fill in the blanks:-

[**British, eight, traditions, beauty, National Anthem, 26th January**]

1. India has eight union territories.
2. India is a land of varied culture and traditions.
3. On 15th August 1947, India got Independence from British.
4. Our national bird, peacock is a symbol of grace and beauty.
5. Jana, Gana, Mana is our National Anthem.
6. We celebrate our Republic day on 26th January.

Q-3 Write True or False:

	Ans.
1) The name 'India' has arrived from the river Indus.	True
2) On 26th January India got Independence.	False
3) India is the Seventh largest country in the world.	True
4) Gandhi Jayanti is a national festival.	True
5) We should not take care of public properties.	False

Q-4 Match the following:

A	B	Ans.
1) Mumbai	a) garden city of India	c
2) Bengaluru	b) Steel city of India	a
3) Jaipur	c) business capital of India	d
4) Ahmedabad	d) pink city	e
5) Jamshedpur	e) Manchester of India	b

Q-5 Who am I?

1) I am the newly declared state of India Telangana
2) I am located in the northern mountains. My shawls and carpets are very famous Kashmir
3) I am called the food bowl of India Punjab
4) I am the first Indian women to climb mount Everest Bachendri Pal
5) I am the largest seaport of India and an important industrial center Mumbai Port

Q-6 Answer in one word:-

1) India's National Anthem Jana Gana Mana
2) India's National song Vande Mataram
3) India's National bird Peacock
4) India's National flag Tiranga
5) India's National Animal Tiger

Q-7 Identify the pictures and write their names:

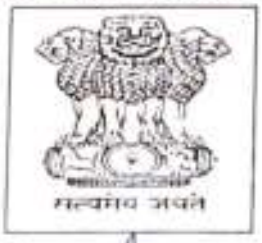

National emblem

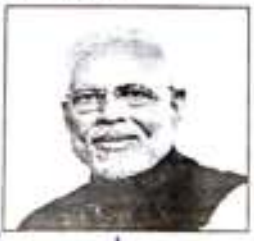

Narendra Modi

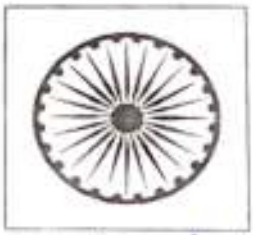

Ashok Chakra

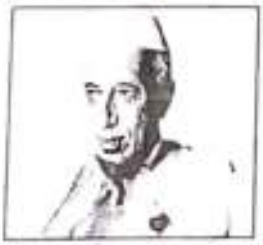

Jawaharlal Nehru

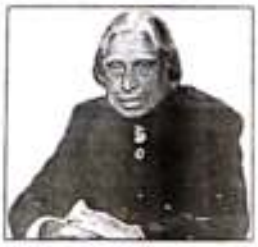

Dr Apj Abdul Kalam

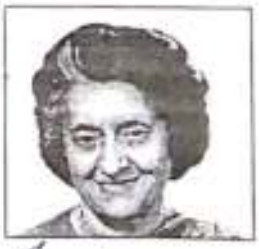

Indira Gandhi

Ae 3/11

SHREE VASISHTHA VIDHYALAYA

SST Worksheet 2023-2024

Name: Priya Std: II - _____

Roll No. _____ Worksheet No: - PA 03-08 Date:- _____

Conceptual Understanding:

Q-1 Tick the correct option:

1) Maharana Pratap was a famous ruler of _____ in Rajasthan.

a) Mewar b) Jaipur c) Jodhpur

2) Chhatrapati Shivaji lived from 1630 to _____.

a) 1670 b) 1680 c) 1690

3) Shri Guru Gobind Singh was the tenth Guru of the _____.

a) Punjabi b) Sikhs c) Christian

4) _____ wanted swaraj for India.

a) Bal Gangadhar Tilak b) Maharana Pratap c) Rani Lakshmibai

5) _____ died fighting against the British.

a) Lokmanya Tilak b) Bhagat Singh c) Rani Lakshmi Bai

6) Who spread the message of peace and truth?

a) Jawahar Lal Nehru b) Rabindranath Tagore c) Mahatma Gandhiji

Q-2 Fill in the blaks:

[Manikarnika, Lokmanya, Shri Guru Gobind singh, Gandhi Jayanti, Jija bai]

1) Bal Gangadhar Tilak was given the Title of Lokmanya.

2) The Khalsa Panth was started by Shri Guru Gobind singh

3) In Childhood, Lakshmi Bai was called Manikarnika.

4) Mahatma Gandhi's birthday on 2nd October celebrated is as Gandhi Jayanti.

5) Shivaji's mother, Jija bai was a very wise and noble lady.

Q-3 Write True or False: **Ans.**

1) Mahatma Gandhi was jailed many times when trying to restore India's independence. True

2) Maharana Pratap was the ruler of Mewar, True

3) Akbar wanted to occupy Pratap's Kingdom. True

4) Jija Bai was the queen of Jhansi. False

Q-4 Who am I?

1) I am known as the "Iron man of India" - Sardar Vallabhbhai Patel
2) I led Dandi March in 1930. - Mahatma Gandhi
3) I am known as the Punjab Kesari - Lala lajpat Rai
4) I formed a party called "Forward Bloc" - Netaji Subhas Chandra Bose
5) I fought for the abolition of sati - Raja Rammohan Roy

Q-5 Match the personalities with their titles:

A	B	Ans
1) Bhagat singh	a) Chacha Nehru	b
2) Jawaharlal Nehru	b) Shahid-E-Azam	a
3) Rabindra Nath Tagore	c) Lokmanya	d
4) Subhas Chandra Bose	d) Gurudev	e
5) Bal Gangadhar Tilak	e) Netaji	c

Q-6 Identify the Picture and write their names:-

1) 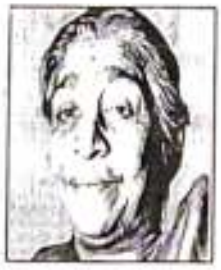
2) 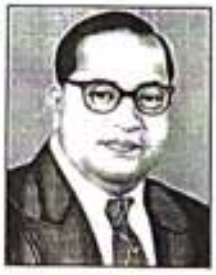
3) 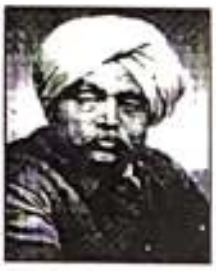
4) 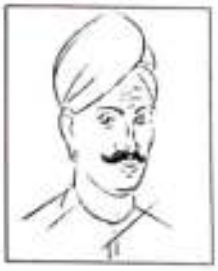

Sarojini Naidu | DR B.R. Ambedkar | Lala Lajpat Rai | Mangal Pandey

Q-7 The underlined word in each sentence is incorrect. Write the correct word.

1) Bapu means <u>leader</u> - father
2) Vallabhabhai was born on <u>2nd October 1869</u> - 31st october 1875
3) Sarojini went to <u>South Africa</u> to study - England
4) <u>Subhash Chandra Bose</u> was called Chacha Nehru - Jawaharlal Nehru
5) Dr.B.R.Ambedkar was born into a <u>rich</u> family - poor

80
3/11

SHREE VASISHTHA VIDHYALAYA

English Worksheet 2023-2024

Name: Answer key Std: II - _____

Roll No. _____ Worksheet No: - PA-03-07 Date:- _____

Conceptual Understanding:

❖ **Read the passage carefully and answer the following questions:-**

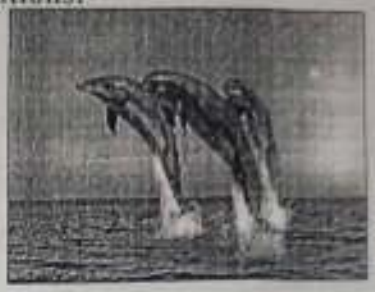

Dolphins are very clever animals. They look like a fish, but they are mammals. This means they have to come up and breathe air. This is why they have a hole on the top of their head, this is their nose. They are very fast swimmers and can jump out of the water. They eat small fish and only big sharks and killer whales can eat them. They also sometimes help people when they are in trouble in water. Dolphins sleep with only half of their brains at a time.

Q-1 Answer the questions:

A) Who looks like a fish?

Ans- Dolphin looks like a fish.

B) Write 'T' for true and 'F' for false statement:- **Ans**

1) Dolphins are not mammals. F
2) Dolphins have a hole on the top of their head. T
3) Dolphins cannot swim. F
4) Dolphins sleep with half of their brain. T

Q-2 Give Meanings:

1) might - strength
2) give praise - be thankful
3) wintry - cold and dry, like winter

Q-3 Circle the odd word in each set:-

i)	pen,	chalk,	paper,	tablet
ii)	tea,	juice,	water,	chocolate
iii)	train,	bees,	cycle,	ship
iv)	cake,	bread,	biscuits,	wafers

Q-4 Say 'yes' or 'No' for the given statements :- **Ans**

i) Robin sang sweetly. Yes
ii) Robin does not sing in the winter season. No
iii) Robin is thankful for the leaves in the autumn. No
iv) Robin sings with all his might. Yes

Grammar:

Q-1 Tick (✓) for correct sentences and cross out (×) for the incorrect sentences.

a) He was chosen as the class captain. ✓

b) They was hungry after playing. ×

c) Where were you at lunch time? ✓

d) Sally and Sunil was at the party. ×

e) The children was in a camp last week. ×

f) Anmol were in his bedroom now. ×

Q-2 Underline the doing words and change into past tense:-

a) Barbie doll wears a shiny dress.

Barbie doll wore a shiny dress.

b) The birds are singing.

The birds were singing.

c) The butterflies fly around the flowers.

The butterflies flew around the flowers.

d) Children go to see the fair.

Children went to see the fair.

Q-3 Recognize and write the Tense for the given statement.

1) I was in my room. Past Tense

2) Next year they will go to Mumbai. Future Tense

3) Today is a holiday. Present Tense

4) Sunil studies in a boarding school. Present Tense

5) I will do my best. Future Tense

6) Yesterday, I sowed the seeds in my fields. Past Tense

Q-4 Put the following verbs in the given chart.

[Steal, eats, will play, wrote, will jump, flew, come, went, will climb]

No.	Present tense	Past tense	Future tense
1	Steal	wrote	will play
2	eats	flew	will jump
3	come	went	will climb

31/11

SHREE VASISHTHA VIDHYALAYA

English Worksheet 2023-2024

Name: Answer key Std: II -

Roll No. Worksheet No: - PA-03-08 Date:

Conceptual Understanding:

Q-1 Read the following passage carefully and answer the following question:-

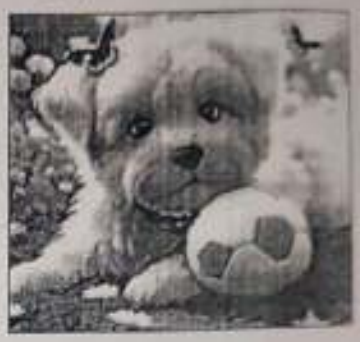

Milky is a little white dog. Milky likes to jump and run. He likes to run after a ball. He likes to run after colourful butterflies. He wants to play. He wants a new friend. Milky sees a little black kitten. He runs to the kitten and plays with her. He has a new friend to play. They have fun together.

A) Answer the question:

i) Who is Milky?

Ans - Milky is a little white dog.

B) Tick (✓) the correct option.

i) Milky likes to run after a ball and colourful butterflies.

✓ a) colourful butterflies b) kitten

ii) Milky wants a new friend

a) rabbit ✓ b) friend

iii) Milky plays with a kitten

✓ a) kitten b) butterfly

Q-2 Make sentences.

1) balloon A balloon seller sells colourful balloon.

2) zoo We can see different types of animals in the zoo

3) giant wheel Giant wheel is the attraction of the fair.

Q-3 Say 'Yes' or 'No' for the following statement:

1) Adi got lost in the crowd. Yes

2) Adi has no friend. No

3) Grandpa took Adi to the zoo on Tuesday. Yes

4) Adi did not like toy train ride. No

Q-4 Complete the words:

1) G I A N TWH E E L
2) G H O ST
3) T I C K E TS
4) P U P P ET
5) M E RRY - GO - R O U ND
6) C L O W N

Grammar:-

Q-1 Change the verbs from present tense to past tense:

1) eat ate
2) sing sang
3) drink drank
4) see saw
5) sleep slept
6) write wrote
7) speak spoke
8) go went
9) tell told

Q-2 Fill in the blank with has, have or had:

1) My brother has a new phone now.
2) Yesterday, you had taken my pencil.
3) An elephant has four legs and a big trunk.
4) All the houses have blue windows.
5) Everyone has a ticket for the show.
6) Last year my dad had a car.

Q-3 Choose the correct noun for the following:

1) The baby crawls on the floor **[baby/babies]**
2) Boys like to swim. **[Boy/Boys]**
3) Frogs live in water and on land **[Frog/Frogs]**
4) The monkey swings on the trees. **[monkeys/monkey]**
5) These men bring vegetables. **[man/men]**

Q-4 Tick (✓) the correct option:-

1) John **[do/does]** his work on time.
2) The children **[go/goes]** to the park in the evening.
3) I **[do/does]** my homework myself.
4) He **[sing/sings]** very well.
5) You **[like/likes]** to eat a mango.
6) Asha **[look/looks]** after the plants.

SHREE VASISHTHA VIDHYALAYA

Hindi : II-Language Worksheet 2023-24

Name : - _____ Std.:- II - _____

Roll No. :- _____ Worksheet No. PA3-08 Date : - _____

रचनात्मकता

प्र-१ सही विकल्प पर '✓' लगाइए।

१) सूरज दादा कहाँ छिप गए थे ?

क) घर में ख) बादलों में (✓) ग) रज़ाई में

२) तितली के पंख कैसे होते हैं ?

क) रंग-बिरंगे (✓) ख) सफ़ेद ग) काले

३) मिनी चाँद को क्या भेजना चाहती थी ?

क) ई-मेल (✓) ख) पत्र ग) कार्ड

प्र-२ प्रश्नों के उत्तर लिखिए।

१) मिनी को कहानी किसने सुनाई ?

उत्तर: मिनी को कहानी नानी ने सुनाई।

२) मिनी ने किसकी मदद से पत्र लिखा ?

उत्तर: मिनी ने भैया की मदद से पत्र लिखा।

३) तितली किससे बातें करती है ?

उत्तर: तितली फूलों से बातें करती है।

४) सबका मन कौन हरषाती है ?

उत्तर: सबका मन तितली हरषाती है।

प्र-३ शब्द और वाक्य का उचित मिलान कीजिए।

अ	ब	उत्तर:
१) मिनी	क) तितली बहुत सुंदर लगती है।	१) - ग
२) नानी ने	ख) फूलों पर मँडराती है।	२) - घ
३) तितली	ग) एक लडकी का नाम था।	३) - ख
४) रंग-बिरंगी	घ) मिनी को चाँद की कहानी सुनाई।	४) - क

प्र-४ चित्र देखकर अलग अर्थ वाले शब्द पर '×' लगाइए।

१) 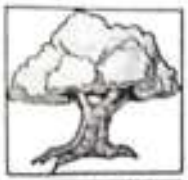 - पेड़ / वृक्ष / लड़की (×) ३) 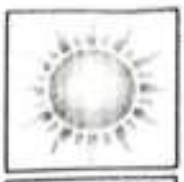 - सूर्य / सूरज / फूल ×

२) 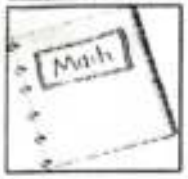 - पुस्तक / पत्र × / किताब ४) 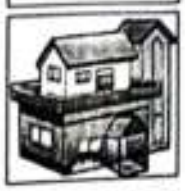 - गृह / घर / कार ×

प्र-५ दिए गए शब्दों का अर्थ लिखिए।

१) आकाश - आसमान ४) युवा - जवान

२) बुलावा - आने को कहना ५) हरषाती - खुश करती

३) मँडराना - चक्कर लगाते रहना ६) रूठी - नाराज़ हुई

गिनती

प्र-१ दिए गए शब्द के सही अंक पर '✓' लगाइए।

१) चौबीस - २७, ४४, २४, ✓ ५३

२) तैंतीस - २९, ३५, ३२, ३३ ✓

३) बयालीस - ५२, ४२, ✓ ५५, ४४

४) उनचास - ५२, ३६, ४९, ✓ ४७

प्र-२ दिए गए अंकों को जोड़कर शब्दों में लिखिए।

१) २३ + २ = पच्चीस ३) ४४ + ५ = उनचास

२) ३७ + ३ = चालीस ४) ४३ + ७ = पचास

व्याकरण

प्र-१ कोष्ठक में से सही शब्द चुनकर लिखिए।

सुंदर,	बडा,
हरी,	लाल,
गरम	

१) बड़ा हाथी ४) हरी घास

२) गरम चाय ५) लाल सेब

३) सुंदर मोर

प्र-२ सही क्रिया शब्द चुनकर वाक्य पूरे कीजिए।

१) चिड़िया उड़ती है। (चढ़ती / उड़ती)

२) दर्जी कपड़े सिलता है। (सिलता / मिलता)

३) कुत्ता भौंकता है। (चौंकता / भौंकता)

४) अमित गाना गाता है। (गाता / खाता)

SHREE VASISHTHA VIDHYALAYA

Hindi : II-Language Worksheet 2023-24

Std.:- II - _____

Name :- _____ Date :- _____

Roll No. :- _____ Worksheet No. PA3-07

रचनात्मकता : अपठित गद्यांश

सुरेश और मानव पक्के मित्र थे। वे दोनों दूसरी कक्षा में पढ़ते थे। वे पढ़ाई में एक दूसरे की मदद करते थे। एक दिन वे मेला देखने गए। वहाँ बहुत-से झूले थे। खाने-पीने की दुकानें थी। कुछ लोग बतख के आकार वाली नाव में बैठकर मजे कर रहे थे। मानव भी उसमें बैठना चाहता था। लेकिन उसके पास पैसे नहीं थे। सुरेश ने टिकट के लिए बीस रुपए दिए। मानव ने उसे धन्यवाद दिया।

प्र-१ उपर्युक्त गद्यांश पढ़कर प्रश्नों के उत्तर लिखिए।

क) खाली स्थान भरिए।

१) सुरेश और मानव पक्के ..... मित्र थे।

२) एक दिन वे मेला ..... देखने गए।

३) वहाँ बहुत-से ..... झूले ..... थे।

४) मानव ने उसे धन्यवाद ..... दिया।

ख) प्रश्नों के उत्तर एक शब्द में लिखिए।

१) सुरेश और मानव कौन-सी कक्षा में पढ़ते थे ? - ..... दूसरी .....

२) सुरेश ने टिकट के कितने रुपए दिए ? - ..... बीस .....

प्र-२ वाक्यों के आगे सही '✓' और गलत '×' का निशान लगाइए।

१) नानी जी ने मिनी को सूरज की कहानी सुनाई। (×)

२) चुनमुन भैया ने कंप्यूटर पर पत्र टाइप किया। (✓)

३) चाँद को मिनी का ई-मेल मिल जाता है। (×)

४) हमें तितली को पकड़ना चाहिए। (×)

५) तितली फूलों से रंग लेती है। (✓)

प्र-३ एक जैसी आवाज़ वाले शब्द चुनकर लिखिए।

(वरदी, विनती, मीत, माली)

१) गीत - ..... मीत .....

२) सरदी - ..... वरदी .....

३) गिनती- ..... विनती .....

४) डाली - ..... माली .....

प्र-४ चित्र देखकर वाक्य पूरे कीजिए।

१) 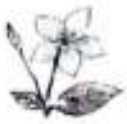 फूल पर 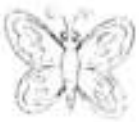 तितली मँडरा रही है।

२) 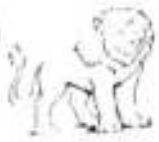 शेर जंगल में रहता है।

३) 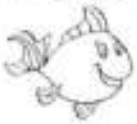 मछली पानी में तैरती है।

४) 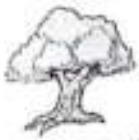 पेड़ पर 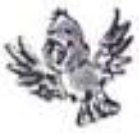 चिड़िया बैठी है।

प्र-५ वाक्य में रेखांकित शब्द किसके लिए आए हैं ? लिखिए।

१) तितली के पास आओ तो वह उड़ जाती है। - तितली

२) बच्चों ने कहा - तितली हमसे तुम रूठी हो क्यों ? - बच्चों

३) राम ने माँ से कहा - मुझे सेब खाना है। - राम

४) मीना ने दादी से पूछा - आप क्या पढ़ रही हो ? - दादी

गिनती

प्र-१ दिए गए अंको को शब्दों में लिखिए।

क) ४५ - पैंतालीस ग) ३२ - बत्तीस

ख) २५ - पच्चीस घ) ५० - पचास

प्र-२ दिए गए अंकों को सही क्रम में लिखिए।

१) ३५, ३२, ३६, ३३, ३४ - ३२, ३३, ३४, ३५, ३६

२) ५१, ५५, ५२, ५४, ५३ - ५१, ५२, ५३, ५४, ५५

व्याकरण

प्र-१ चित्र देखकर उचित क्रिया पर सही '✓' लगाइए।

१) 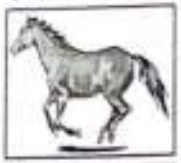
- घोड़ा सो रहा है।
- घोडा दौड़ रहा है। (✓)

२) 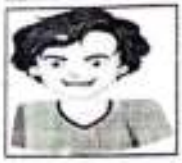
- लडका हँस रहा है। (✓)
- लडका सो रहा है।

३) 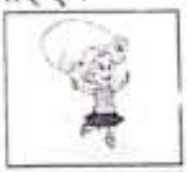
- टीना नाच रही है।
- टीना रस्सी कूद रही है। (✓)

४) 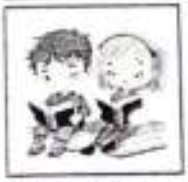
- बच्चे पढ़ रहे हैं। (✓)
- बच्चे गा रहे हैं।

प्र-२ वाक्यों में आए विशेषण शब्द पर 'O' गोला बनाइए।

१) चुनमुन बंदर (नटखट) था।

२) तोता (हरे) रंग का होता है।

३) यह अंगूर (खट्टे) हैं।

४) मेरे पास (दो) किताबें हैं।

SHREE VASISHTHA VIDHYALAYA

Hindi - III Language Worksheet 2023-24

Name : - Teacher Copy. Std.:- II - _____

Roll No. :- _____ Worksheet No. PA3-03 Date : - _____

प्र-१ खाली स्थान में क्रमानुसार वर्ण भरें ।

१) क ख ग घ ङ

२) ट ठ ड ढ ण

३) प फ ब भ म

प्र-२ वर्ण जोड़कर शब्द बनायें ।

१) न → थ, ख

१) नथ

२) नख

२) ब → स, ल

१) बस

२) बल

प्र-३ दिए गए वर्ण से शुरू होने वाले सही शब्द पर '✓' लगायें ।

१) म	=	भवन	महल ✓	नल
२) फ	=	फल ✓	तल	धन
३) द	=	नमक	फन	दरजी ✓

प्र-४ चित्र देखकर सही वर्ण लिखें ।

१) 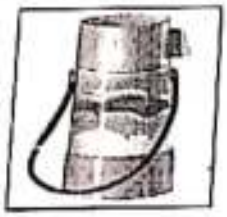 - थ

२) 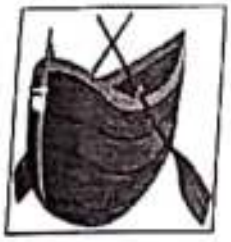 - न

३) 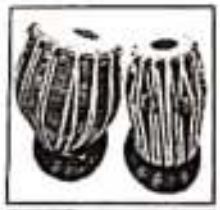 - त

४) 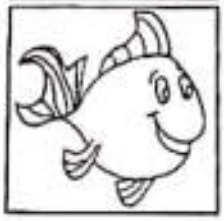 - म

Scanned with CamScanner

प्र-५ चित्रों को पहचानकर उनके नाम से मिलान करें।

अ	ब
१) 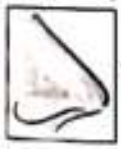	क) भवन
२) 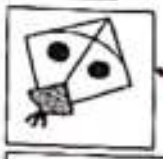	ख) माला
३) 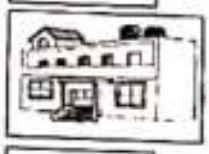	ग) नाक
४) 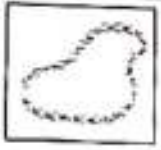	घ) पतंग

प्र-६ 'भ' वाले वर्ण को पहचानकर गोला 'O' लगायें।

अ	च	(भ)	ज
म	(भ)	ख	न
त	(भ)	द	(भ)
ट	ठ	(भ)	भ

गिनती

प्र-१ बीच वाले अंक लिखें।

क) २ ...३... ४ ग) ८ ...९... १०

ख) ५ ...६... ७ घ) ४ ...५... ६

प्र-२ अंक को शब्द में लिखें।

१) २ - ...दो... २) ४ - ...चार... ३) १ - ...एक...

प्र-३ आगे वाले अंक लिखिए।

क) ...३... ४ ग) ...५... ६

ख) ...७... ८ घ) ...९... १०

Scanned with CamScanner

SHREE VASISHTHA VIDHYALAYA

Maths Worksheet 2023-2024

Name: _____ Std: II - _____

Roll No. _____ Worksheet No: - PA 3- 07 Date:- _____

Conceptual Understanding

Q-1 Divide equally by forming groups.

1)

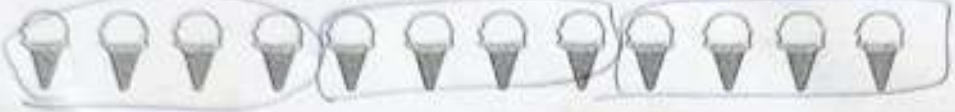

12 ice – creams among 3 people. 12 ÷ 3 = 4

2)

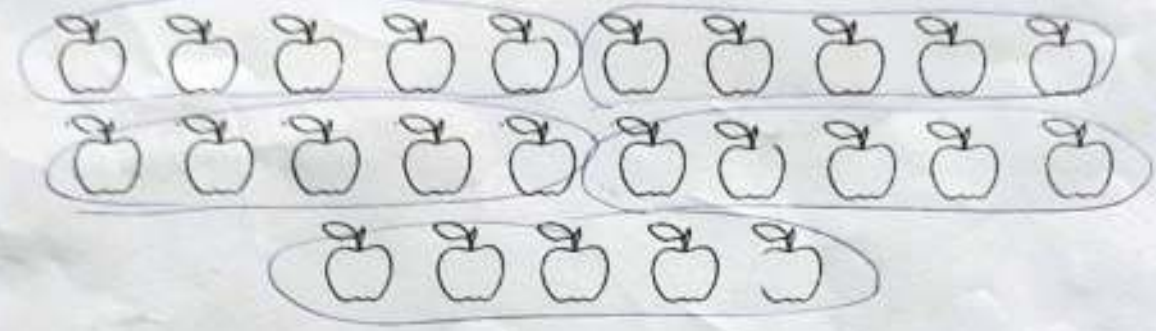

25 apples among 5 people 25 ÷ 5 = 5

Q-2 Divide.

a) 9) 81 (9
−81
00

b) 7) 35 (5
−35
00

c) 5) 45 (9
−45
00

d) 6) 26 (4
−24
02

e) 10) 51 (5
−50
01

a)	b)	c)	d)	e)
Q= 9	Q= 5	Q= 9	Q= 4	Q= 5
R= 0	R= 0	R= 0	R= 2	R= 1

Q-3 Divide with the help of a number line.

a)

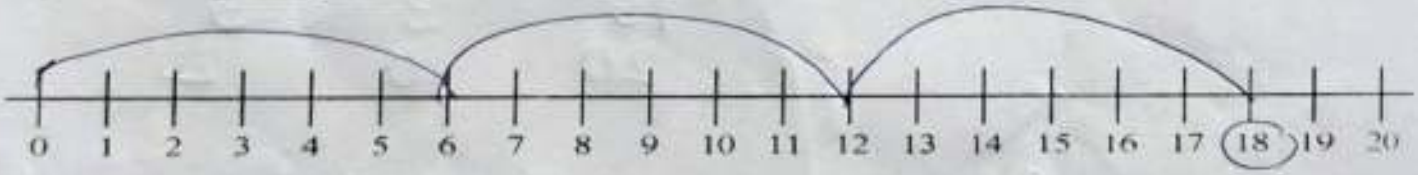

18 ÷ 6 = 3

b)

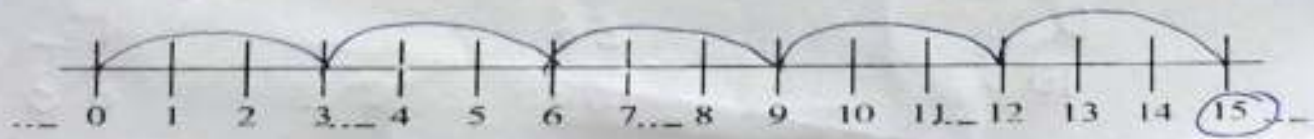

15 ÷ 3 = 5.

Scanned by PDF Scanner

Q-4 Write 'T' for true and 'F' for false.

1) 30 ÷ 3 = 10 — F
2) 40 ÷ 8 = 8 is a correct division. — F
3) 42 ÷ 6 = 7 means 6 × 7 = 42. — T
4) Any number divided by 1, the result is 1. — F

Mental Ability

Q-1 Tick (✓) the correct answer.

1) When a number is divided by itself, the result is _____.
   a) 0 ✓b) 1 c) the number itself
2) When 56 is divided by 7, the quotient is _____.
   ✓a) 8 b) 9 c) 7
3) In division method, the number which is left over is called a _____.
   a) quotient b) divisor ✓c) remainder
4) The number to be divided is called a _____.
   a) divisor ✓b) dividend c) quotient
5) Division means repeated _____.
   a) addition ✓b) subtraction c) multiplication
6) 35 rose flowers are equally divided into 7 bunches. How many flowers will be there in each bunch?
   a) 10 ✓b) 5 c) 7
7) _____ ÷ 1 = 6
   a) 1 b) 20 ✓c) 6

Q-2 Divide.

1) 45 ÷ 5 = 9
2) 80 ÷ 10 = 8
3) 24 ÷ 6 = 4
4) 36 ÷ 4 = 9
5) 18 ÷ 2 = 9
6) 56 ÷ 7 = 8
7) 9 ÷ 9 = 1
8) 30 ÷ 6 = 5
9) 24 ÷ 1 = 24
10) 0 ÷ 3 = 0

Q-3 Write the division fact for the repeated subtraction.

1) 12 – 3 – 3 – 3 – 3 = 0 — 12 ÷ 3 = 4
2) 25 – 5 – 5 – 5 – 5 – 5 = 0 — 25 ÷ 5 = 5
3) 15 – 3 – 3 – 3 – 3 – 3 = 0 — 15 ÷ 3 = 5
4) 20 – 10 – 10 = 0 — 20 ÷ 10 = 2

Tables

1) 3 × 8 = 24
2) 5 × 5 = 25
3) 0 × 7 = 0
4) 1 × 10 = 10
5) 4 × 4 = 16
6) 6 × 7 = 42
7) 7 × 8 = 56
8) 4 × 9 = 36
9) 8 × 3 = 24
10) 7 × 3 = 21
11) 2 × 6 = 12
12) 9 × 7 = 63

Scanned by PDF Scanner

SHREE VASISHTHA VIDHYALAYA

Maths Worksheet 2023-2024

Name: Answer key. Std: II - 3

Roll No. _____ Worksheet No: - PA 3- 08 Date:-

Conceptual Understanding

Q-1 Aman visited a fair and he counted the number of different types of stalls. Look at the given table and answer the questions that follow.

Type of stall	Names of Stalls
Games stall	15
Food Stall	20
Toys Stall	12
Clothes Stall	5
Handicraft Stall	3

a) Which stall is maximum in number? → Food stall

b) Which stall is the minimum in number? → Handicraft stall

c) How many stalls are there is all? → 55

d) Name the stalls that are less than 10? → clothes and handicrafts stalls

e) Name the stalls that are more than 10? → Toys, food and games stalls.

Q-2 Read the given pictograph and answer the questions that follows.

Shops	Number of Pencils Sold
A	
B	
C	
D	

Each / stands for 2 pencils.

a) How many pencils were sold by shop B? 20

b) How many pencils were sold by shop D? 14

c) Which shop sold minimum number of pencils? Shop : C.

d) How many pencils were sold in all? 62.

Mental Ability:-

Q-1 Fill in the even numbers.

1) 110, 112, 114, 116, 118, 120, 122

2) 144, 146, 148, 150, 152 154 156

Scanned by PDF Scanner

Q-2 Fill in the odd numbers.

1) 134, 135, 136, 137, 138, 139, 140, 141, 142, 143

2) 186, 187, 188, 189, 190, 191, 192, 193, 194, 195, 196, 197

Q-3 Count the things and write whether the number is odd or even by pairing.

1) 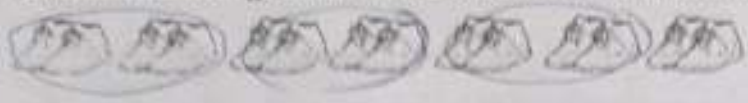 = 7 Odd number

2) 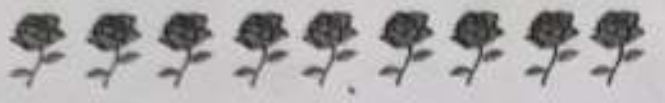 = 9 Odd number

3) 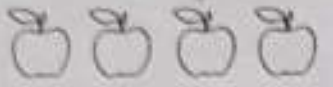 = 4 Even Number

4) 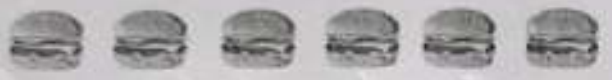 = 6 Even number

5) 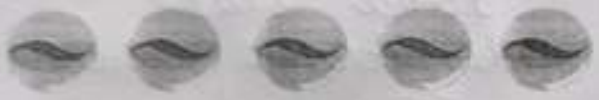 = 5 Odd number

Q-4 Circle the odd numbers and cross the even numbers.

27	~~34~~	~~18~~	21	43
65	81	13	49	29
~~78~~	35	81	~~92~~	85
13	45	~~36~~	~~20~~	~~100~~

Tables

1) 7 × 4 = 28
2) 6 × 10 = 60
3) 8 × 7 = 56
4) 0 × 9 = 0
5) 8 × 9 = 72
6) 9 × 2 = 18
7) 6 × 5 = 30
8) 5 × 7 = 35
9) 6 × 10 = 60
10) 10 × 6 = 60
11) 10 × 9 = 90
12) 6 × 8 = 48
13) 7 × 9 = 63
14) 8 × 6 = 48
15) 9 × 9 = 81

1/12

Scanned by PDF Scanner

SHREE VASISHTHA VIDHYALAYA

Answer Key

Science Worksheet 2023-2024

Name: _____ Std. II - _____

Roll No. _____ Worksheet No: - PA-03-07 Date - _____

Conceptual Understanding:

Q-1 Choose the correct option:

1) A pucca house is made of

a) bricks b) stones c) cement ✓d) all of these

2) A house made of blocks of ice is called

a) caravan b) house c) stilt ✓d) igloo

3) Which of these is used to make a kutcha house?

✓a) mud and straw b) stones c) bricks d) ice blocks

4) Which type of clothes do we wear in winter?

✓a) woollen b) cotton c) silk d) none of the above

5) Cotton clothes are for

✓a) summer b) winter c) monsoon d) none

Q-2 Write 'T' for true and 'F' for false statements:

	Ans.
1) A kutcha house can be small or big.	False
2) Igloo is a house on wheels.	False
3) We get wool and silk from animals.	True
4) Stilt houses are made of block of ice.	False
5) We wear clothes according to different seasons.	True

Q-3 Match the following:

A	B	Ans.
1) apartment	a) protect us from heat	1- e
2) caravan	b) monsoon season	2- d
3) rain coats	c) hilly regions	3- b
4) sloping roofs	d) movable house	4- c
5) cotton clothes	e) large buildings	5- a

Q-4 Circle the odd one out

1) sweater	(Raincoat)	muffler	socks
2) cap	(gumboot)	goggles	shorts
3) Raincoat	umbrella	(muffler)	gumboots

Q-5 Circle the correct word in each sentences to make it correct.

1) Kutcha houses are **safe / unsafe** in rain and storm.
2) Houses like house boats and tents are **temporary / permanent** houses.
3) In different season we wear **same / different** clothes.
4) Woollen clothes keeps us **warm / cool** during winter.
5) There are **one / many** kind of houses.

Q-6 Rewrite the following incorrect statements by correcting the underlined words:

1) The houses found in plains have rounded or dome-shape roofs.

   The houses found in snow-covered places have rounded or dome-shaped roofs.

2) Houses in plains have sloping roofs.

   Houses in hilly areas have sloping roofs.

3) The houses found in hills have flat roofs.

   The houses found in plains have flat roofs.

Q-7 Write any two materials which are needed to build the following types of houses.

1) Kutcha house Mud and straw
2) Pucca house Cement and bricks

Scientific skills:

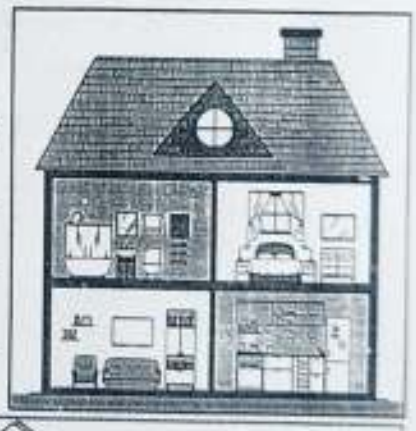

Q-1 Name the following in a house.

1) A room to receive guests Drawing room
2) A room to cook food. Kitchen
3) A room to take bath. Bathroom
4) A room to sleep. Bedroom

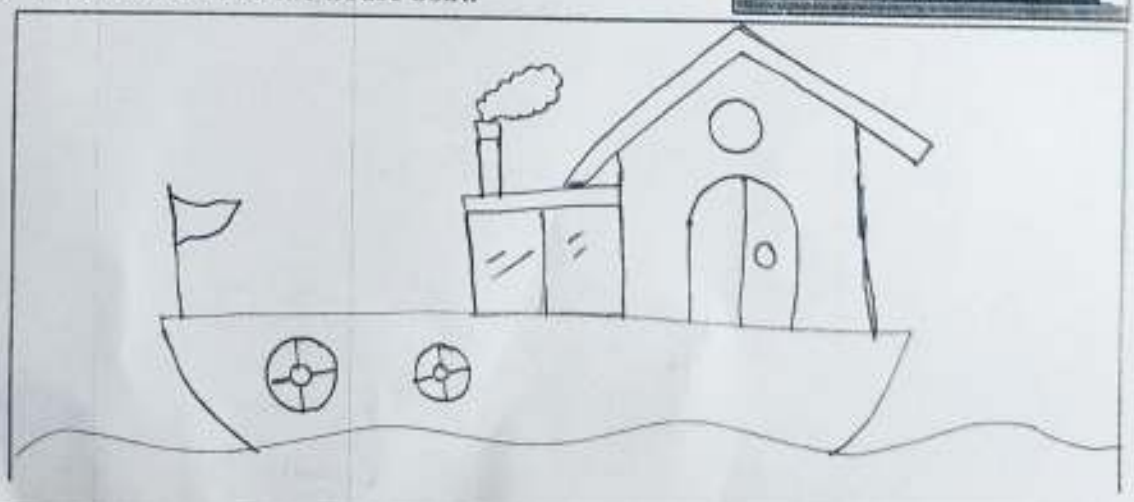

Q-2 Draw and colour the house boat.

Q4 3/11

SHREE VASISHTHA VIDHYALAYA Answer Key

Science Worksheet 2023-2024

Name: _____ Std. II - _____

Roll No. _____ Worksheet No: - PA-03-08 Date :- _____

Conceptual Understanding:

Q-1 Fill in the blanks from the given options:

[tease, fight, play, stop, sharp, go, rules, zebra crossing]

1) We should always cross the road at the zebra crossing
2) Follow rules while crossing road.
3) Do not play with sharp objects like blades and knives.
4) Red light means to stop and green light means to go
5) Do not play on the road.
6) Do not tease animals.
7) Do not fight while playing.

Q-2 Write 'T' for true and 'F' for false statements.

1) We should crowd around a hurt person for help. False
2) We should not walk on the foot path. False
3) We should ask our mother or father if we want to use electric gadgets. True
4) We should put ice cubes on a burn. True

Q-3 Match the following.

A	B	Ans.
1) We should not touch electric switch	a) near water	d
2) We should not leave school	b) on a foot path	c
3) We should walk	c) with a stranger	b
4) While travelling we should not	d) with wet hands	e
5) We should not play	e) disturb the driver	a

Q-4 Answer in one word:

1) The condition of being protected from harm. Safety
2) Black and white stripes like a zebra on the road for people to cross. Zebra crossing
3) An underground passage or tunnel for people to cross the road. Subway
4) Traffic light tells us to wait. Yellow
5) A box contain primary medicines. First Aid Box

Scientific skill

Q-1 Identify the following road signs and write its name from the box.

[Turn left, school ahead, no parking, no entry, parking, Turn right, zebra crossing, hospital ahead, petrol pump ahead]

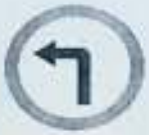

Turn left

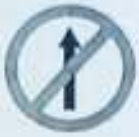

no entry

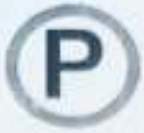

Parking

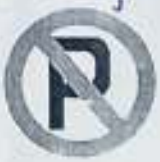

no parking

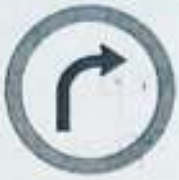

Turn right

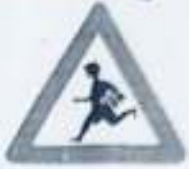

School ahead

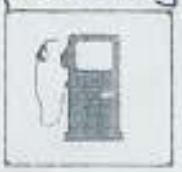

Petrol pumpahead

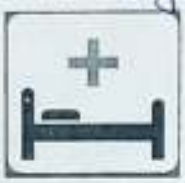

hospital ahead

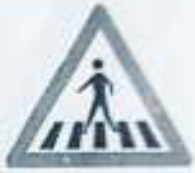

zebra crossing

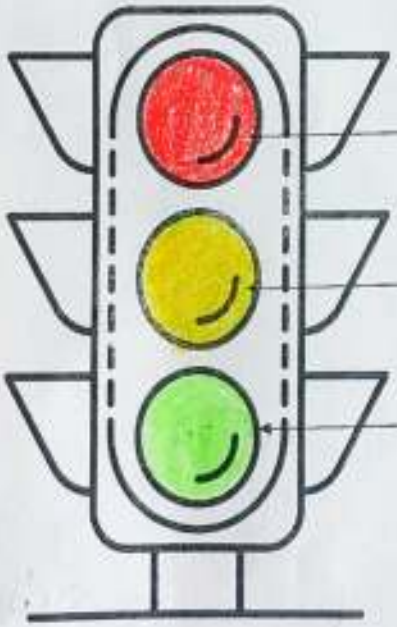

Q-2 Colour the traffic lights and write what each colour stands for.

Stop

wait

go

31/11

SHREE VASISHTHA VIDHYALAYA

Computer Worksheet 2023-24

Name: _____ **Std: - II – _____**

Roll No. _____ Worksheet No: PA3-04 Date:-_____

Q-1 Fill in the blanks.

Drawing area,	**paintbrush,**	**text,**	**Flip,**	**draw,**	**Rotate**

1) You can **draw** and colour a picture on a computer using paint program.
2) Paint was known as **Paintbrush**.
3) **Rotate** feature changes the position of the picture at different angels.
4) We use **text** tool to type text in the paint program.
5) **Flip** feature creates mirror image of the picture.
6) We can draw and edit pictures in the **Drawing area**.

Q-2 Tick '✓' the correct option.

1) _____ tool is used for freehand drawing.
   a) Text **b)** Pencil **c)** Eraser
2) _____ tool is used to pick a color from an image.
   a) Shapes **b)** Colors **c)** Color picker
3) _____ is used to change the size of the drawing by making small or big.
   a) Resize **b)** Skew **c)** Both
4) _____ tool is used to see the drawing in a larger size.
   a) Rectangle **b)**Text **c)** Magnifier
5) _____option is used to select drawing or any part of drawing.
   a) Resize **b)** Select **c)** Text
6) _____tool is used for drawing circles and ovals.
   a) Oval **b)** Rectangle **c)** Color 2
7) _____is used to remove the drawing from its original place.
   a) Cut & Paste **b)** Copy & Paste **c)** Both

Q-3 Write 'T' for true and 'F' for false statement.

1) The Fill with Color tool is used to fill a selected colour in shapes. **T**
2) Copy and Paste is used to copy image from one place to another place. **T**
3) We cannot change the size of the eraser. **F**
4) Brushes tool is used to draw lines that are different in appearance. **T**
5) Rectangle tool is used for drawing rectangle and square. **T**
6) You cannot type any text in the drawing area. **F**

Q-4 Circle the correct answer.

1) **Oval** / **Line** tool is used to draw circle and oval shapes.
2) In the Colors group, **Color 1** / **Color 2** button is used for foreground colour.
3) **Skew** / **Resize** option is used to stretch an image from one end .
4) **Crop** / **Rotate** feature s used to show only the selected part of the image.
5) **Tool box** / **Color box** is at the top right side of the Paint program**.**
6) There are **4** / **6** tools present in the Tools group**.**

Q-5 Circle the correct group for the following pictures.

1) 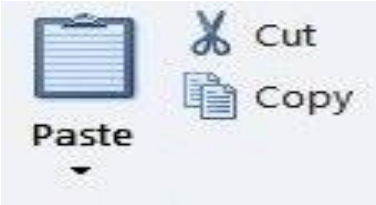

Image / **Clipboard**

2) 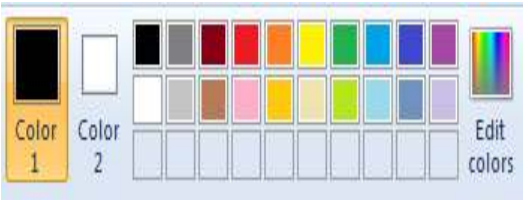

Color box / **Tool box**

3) 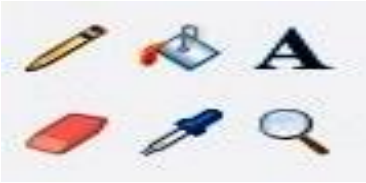

Shapes / **Tools**

4) 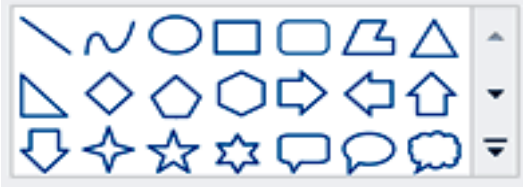

Image / **Shapes**

Q-6 Match the names of tools with their pictures.

A		B	Ans
1) Fill with color tool	a)	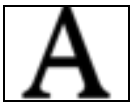	1) - e
2) Magnifier tool	b)	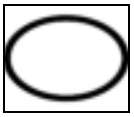	2) - f
3) Oval tool	c)	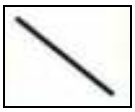	3) - b
4) Text tool	d)	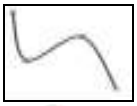	4) - a
5) Line tool	e)	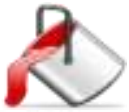	5) - c
6) Curve tool	f)	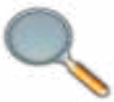	6) - d

SHREE VASISHTHA VIDHYALAYA

Gujarati : III-Language Worksheet 2023-2024

Name : - _____ Std :- II – _____

Roll No. :- _____ Worksheet No : PA3 - 03 Date : - _____

સર્જનાત્મક

પ્ર-૧ પહેલા આવતો મૂળાક્ષર લખો.

૧) ત થ
૨) બ ભ
૩) ઘ ઙ
૪) ફ બ
૫) ક્ર ત
૬) ઘ ન
૭) મ ય
૮) જ ઝ

પ્ર-૨ આપેલા ચિત્રને તેના પહેલા અક્ષર સાથે જોડો.

અ	બ
૧) 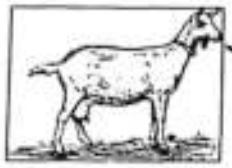	ક
૨) 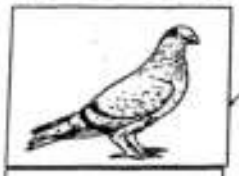	બ
૩) 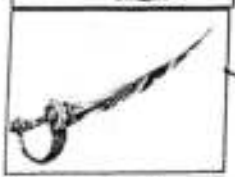	ન
૪) 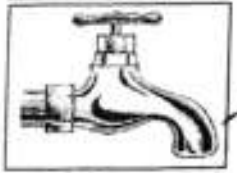	ત
૫) 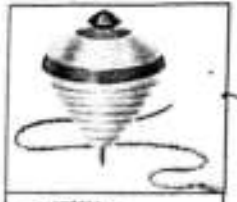	મ
૬) 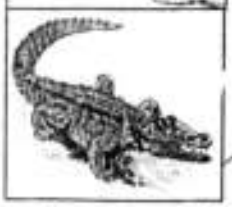	ભ

પ્ર-૩ આપેલા અક્ષરને જોડી શબ્દ બનાવો.

૧) ગ + ર + મ = ગરમ
૨) મ + ગ + ન = મગન
૩) જ + ન + ક = જનક
૪) મ + ન = મન
૫) જ + ગ + ત = જગત
૬) ત + ન = તન

પ્ર-૪ સમાન અક્ષરના જોડકાં જોડો.

૧) ણ	ક) ક
૨) દ	ખ) ય
૩) ન	ગ) ણ
૪) ય	ઘ) ન
૫) ક	ચ) દ

પ્ર-૫ સૌથી મોટી સંખ્યા પર 'O' કરો.

૧) ૮ ૪ (૯) ૬

૨) ૧૦ ૧૩ (૧૫) ૧૨

૩) (૧૪) ૧૧ ૧૦ ૯

૪) ૨ ૫ (૯) ૭

પ્ર-૬ પછી આવતી સંખ્યા લખો.

૧) ૯ - ૧૦

૨) ૧૩ - ૧૪

૩) ૧૧ - ૧૨

૪) ૭ - ૮

૫) ૬ - ૭

૬) ૧૪ - ૧૫

પ્ર-૭ આપેલી સંખ્યાને ચિત્ર સાથે સરવાળો કરી જવાબ અંકમાં લખો.

૧) ૫ + ૪ ☺☺☺☺ = ૯

૨) ૧૦ + ૨ ☼☼ = ૧૨

૩) ૭ + ૬ ☆☆☆☆☆☆ = ૧૩

૪) ૩ + ૭ △△△△△△△ = ૧૦

પ્ર-૮ ચિત્ર ઓળખી તેનો પહેલો વર્ણ લખો.

૧) 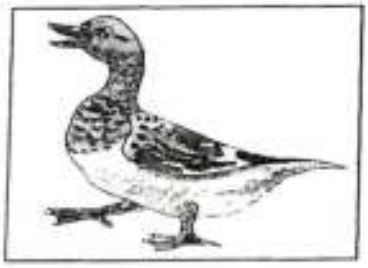

બ

૩) 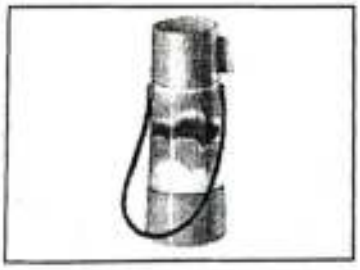

ટ

૫) 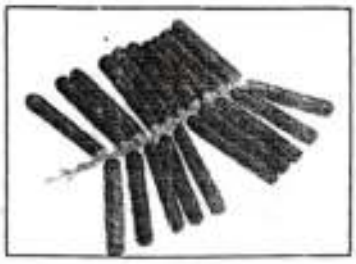

ફ

૨) 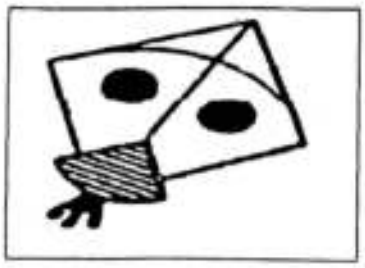

પ

૪) 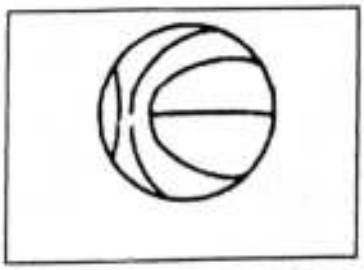

ઇ

૬) 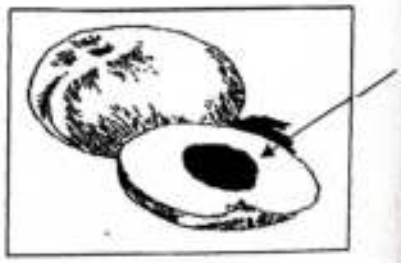

ઠ

SHREE VASISHTHA VIDHYALAYA

Gujarati Worksheet 2023-2024

Name : - _____ Std :- II - A / B

Roll No. :- _____ Worksheet No : PA3 - 07 Date : - _____

સર્જનાત્મક

ગદ્યાંશ

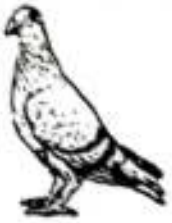

કબૂતર ઘર આંગણાનું પક્ષી છે. કબૂતરનું શરીર સુડોળ અને ભરાવદાર હોય છે. કબૂતર રાખોડી કે સફેદ રંગનું હોય છે. કબૂતરની ચાંચ નાની હોય છે. કબૂતરના પગ રતૂમડા હોય છે. કબૂતર દાણા અને જીવડા ખાય છે. કબૂતર 'ઘૂ...ઘૂ...ઘૂ...' અવાજે બોલે છે. કબૂતરને 'પારેવાં' પણ કહે છે. કબૂતરને શાંતિદૂત માનવામાં આવે છે.

પ્ર-૧ ઉપરનાં ગદ્યાંશ પરથી નીચેનાં પ્રશ્નોનાં જવાબ આપો.

ક) નીચે આપેલી ખાલી જગ્યા પૂરો.

૧) કબૂતર ઘર આંગણા નું પક્ષી છે.

૨) કબૂતરની ચાંચ નાની હોય છે.

૩) કબૂતર દાણા અને જીવડા ખાય છે.

૪) કબૂતરના પગ રતૂમડા હોય છે.

ખ) નીચેના વાક્યોમાંથી જે ખરાં હોય તેની સામે '✓'ની અને ખોટાં હોય તેની સામે '×' ની નિશાની કરો.

૧) કબૂતરનું શરીર બેડોળ હોય છે. (×)

૨) કબૂતરને 'પારેવાં' પણ કહે છે. (✓)

૩) કબૂતર 'ચી..ચી..ચી..' અવાજે બોલે છે. (×)

૪) કબૂતરને 'શાંતિદૂત' માનવામાં આવે છે. (✓)

પ્ર-૨ સમાનાર્થી શબ્દ લખો.

૧) ચંદ્ર - ચાંદો

૨) નોતરું - આમંત્રણ

૩) પરોઢ - સવાર

૪) ભોજન - જમવાનું

૫) રજની - રાત

૬) વાયુ - હવા

પ્ર-૩ ખાલી જગ્યા પૂરો.

૧) મીનીએ ચાંદામામા ને ઈ-મેલ લખાવ્યો.

૨) મીનીનો ઈમેલ ગયો જ નહિ.

૩) મીનીએ એક કાગળ લખીને તૈયાર રાખ્યો.

૪) મીનીને વાર્તા બહુ ગમી.

૫) મમ્મીજીની રોટલી ગોળ.

૬) સાડી પહેરી ફરવા ગઈ.

પ્ર-૪ એક શબ્દમાં જવાબ લખો.

૧) મીનીએ પોતાના ઘરે જમવા માટે કોણે બોલાવવા માંગતી હતી? - ચાંદા મામાને

૨) બધા બાળકો કેવા છે? - ગોળ મટોળ

૩) નાનીમાએ કોની વાર્તા સંભળાવી? - ચાંદા મામાની

૪) બિલાડીને કોણ ખાઈ ગયું? - મગર

૫) મીની ચાંદામામાને શું મોકલશે? - ઈ મેલ

મૂળભૂત ગણતરી

પ્ર-૧ નીચેની સંખ્યાની પછીની સંખ્યા શબ્દમાં લખો.

૧) પિસ્તાળીસ - છેતાળીસ
૨) એકતાળીસ - બેતાળીસ
૩) સુડતાળીસ - અડતાળીસ
૪) ઓગણપચાસ - પચાસ
૫) છેતાળીસ - સુડતાળીસ
૬) તેતાળીસ - ચુમ્માળીસ

પ્ર-૨ નીચેની સંખ્યાની આગળ-પાછળની સંખ્યા લખો.

૧) ૬૧ ૬૨ ૬૩
૨) ૭૦ ૭૧ ૭૨
૩) ૭૪ ૭૫ ૭૬
૪) ૬૭ ૬૮ ૬૯
૫) ૬૪ ૬૫ ૬૬
૬) ૭૮ ૭૯ ૮૦

પ્ર-૩ નીચેની સંખ્યાનો ચિત્ર સાથે બાદબાકી કરી જવાબ અંકમાં લખો.

૧) ૬૮ - ૮ ☼☼☼☼☼☼☼☼ = ૬૦
૨) ૮૦ - ૧૦ ☆☆☆☆☆☆☆☆☆☆ = ૭૦
૩) ૭૫ - ૫ △△△△△ = ૭૦
૪) ૬૬ - ૭ ☺☺☺☺☺☺☺ = ૫૯

વ્યાકરણ

પ્ર-૧ નીચેના શબ્દની લિંગ બદલો.

૧) માતા - પિતા
૨) ઘોડો - ઘોડી
૩) ચકલો - ચકલી
૪) બહેન - ભાઈ
૫) વાઘ - વાઘણ
૬) કાગડી - કાગડો
૭) છોકરો - છોકરી
૮) સિંહ - સિંહણ
૯) ધોબી - ધોબણ
૧૦) કાકા - કાકી

કવિતા (મૌખિક) - ચકીબહેન! ચકીબહેન!

ચકીબહેન ! ચકીબહેન !
મારી સાથે રમવા આવશો કે નહિ, આવશો કે નહિ?
બેસવાને પાટલો, સુવાને ખાટલો,
ઓઢવાને પીછાં આપીશ તને,
આપીશ તને..... ચકીબહેન !

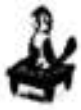

પહેરવાને સાડી, મોરપીંછવાળી,
ઘમ્મરિયો ઘાઘરો આપીશ તને,

આપીશ તને..... ચકીબહેન !

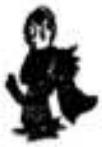

ચક ચક અવાજે ચ ચ કરજે,
ચણવાને દાણા આપીશ તને,

આપીશ તને..... ચકીબહેન !

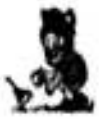

બા નહિ વઢશે, બાપુ નહિ બોલશે,
નાનો બાબો નહ ઝાલશે તને,

નહ ઝાલશે તને..... ચકીબહેન !

SHREE VASISHTHA VIDHYALAYA

Gujarati Worksheet 2023-2024

Name : - _____ Std :- II - A / B

Roll No. :-_____ Worksheet No : PA3 - 08 Date : - _____

સર્જનાત્મક

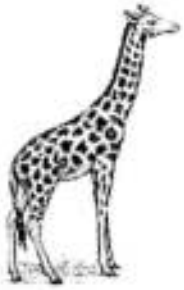

ગદ્યાંશ

જિરાફ દુનિયાનું સૌથી ઊંચુ પ્રાણી છે. જિરાફની ડોક ખૂબજ લાંબી હોય છે. જિરાફ જંગલમાં રહે છે. જિરાફ દેખાવે હરણનાં જેવું હોય છે. જિરાફ શાકાહારી પ્રાણી છે. જિરાફ ઝાડ-પાન અને ઘાસ ખાય છે. જિરાફની પૂંછડી ટૂંકી હોય છે અને તેના કાન નાના હોય છે. જીરાફ અંદાજે ૧૫ ફૂટ જેટલુ ઊંચુ હોય છે.

પ્ર-૧ ઉપરનાં ગદ્યાંશ પરથી નીચેનાં પ્રશ્નોનાં જવાબ આપો.

ક) નીચે આપેલી ખાલી જગ્યા પૂરો.

૧) ....જિરાફ.... દુનિયાનું સૌથી ઊંચુ પ્રાણી છે.

૨) જિરાફ ....જંગલ.... માં રહે છે.

૩) જિરાફ દેખાવે ....હરણ.... ના જેવું હોય છે.

૪) જિરાફના કાન ....નાના.... હોય છે.

ખ) એક શબ્દમાં જવાબ લખો.

૧) જિરાફની ડોક કેવી હોય છે? - ....લાંબી....

૨) જિરાફ અંદાજે કેટલું ઊંચુ હોય છે? - ....૧૫ ફૂટ....

૩) જિરાફની પૂંછડી કેવી હોય છે? - ....ટૂંકી....

પ્ર-૨ ખૂટતા મૂળાક્ષર લખો.

૧) વ....રૂ....સાદ

૨) ચ....પ....ટી

૩) કા....ગ....ળ

૪) દિ....વ....સ

૫) દુ....નિ....યા

૬) પા....ણ....ડી

૭) કો....ઠી....

૮) છો....ક....રાં

પ્ર-૩ નીચેના વાક્યોમાં ખરાં હોય તો '✓' અને ખોટાં હોય તો '×' ની નિશાની કરો.

૧) દાદાજીના ચશ્મા ગોળ છે. (✓)

૨) બિલાડી નદીમાં તરવા ગઈ. (×)

૩) નાનીમાએ મીનીને સૂરજદાદાની વાર્તા સંભળાવી. (×)

૪) મગર બિલાડીને ખાઈ ગયો. (✓)

૫) સૂરજદાદા વાદળ પાછળ છુપાઈ ગયા. (✓)

૬) બિલાડી ઓઢણી પહેરીને ફરવા ગઈ. (×)

પ્ર-૪ ચિત્ર જોઈને યોગ્ય માત્રા લગાવો.

૧) 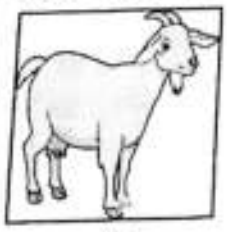

બકરી

૨) 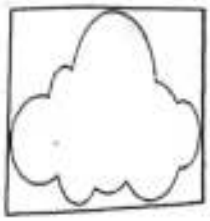

વાદળ

૩) 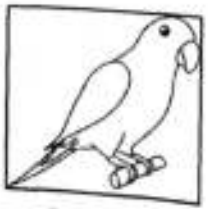

પોપટ

૪) 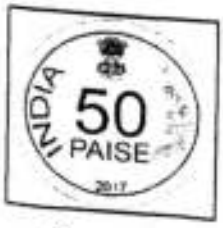

પૈસા

પ્ર-૫ એક વાક્યમાં જવાબ લખો.

૧) રોટલી કેવી હોય છે? - રોટલી ગોળ હોય છે.

૨) બધા બાળકો કેવા છે? - બધા બાળકો ગોળ મટોળ છે.

૩) બિલાડીને શું આવ્યા? - બિલાડી ને ચક્કર આવ્યા.

૪) ભાભા શું ચારતા હતા? - ભાભા ઢોર ચારતા હતા.

૫) તળાવમાં શું હતું? - તળાવમાં મગર હતો.

મૂળભૂત ગણતરી

પ્ર-૧ સૌથી મોટી સંખ્યા પર '☐' કરો.

૧)	૬૪	૬૧	[૭૦]	૬૮
૨)	૫૪	૭૫	[૮૦]	૭૧
૩)	૫૫	[૭૯]	૭૩	૭૬
૪)	[૫૪]	૫૦	૫૧	૪૦

પ્ર-૨ નીચે આપેલી સંખ્યા શબ્દમાં લખો.

૧) ૪૨ - બેતાળીસ

૨) ૪૪ - ચુમ્માળીસ

૩) ૫૦ - પચાસ

૪) ૪૮ - અડતાળીસ

૫) ૪૫ - ત્રિસ્તાળીસ

૬) ૪૧ - એકતાળીસ

પ્ર-૩ નીચે આપેલી સંખ્યાને ચિત્ર સાથે સરવાળો કરી જવાબ અંકમાં લખો.

૧) ૬૪ + ૬ ☺☺☺☺☺☺ = ૭૦

૨) ૭૧ + ૮ ✲✲✲✲✲✲✲✲ = ૭૯

૩) ૫૫ + ૧૦ ☆☆☆☆☆☆☆☆☆☆ = ૬૫

૪) ૭૨ + ૪ △△△△ = ૭૬

વ્યાકરણ

પ્ર-૧ કૌંસમાં આપેલા શબ્દની લિંગ બદલી ખાલી જગ્યા પૂરો.

૧) કાકા મીઠાઈ લાવે છે. (કાકી)

૨) માતાજી રસોઈ બનાવે છે. (પિતાજી)

૩) ચકલી ચી...ચી... કરે છે. (ચકલો)

૪) ભાઈ રાખડી બાંધે છે. (ભાઈ)

૫) દાદીજી વાર્તા કહે છે. (દાદાજી)

૬) કાકી રંગોળી બનાવે છે. (કાકા)

૭) પોપટ જમરૂખ ખાય છે. (પોપટી)