VASISHTHA GENESIS SCHOOL, BARDOLI
(Academic Session: 2024-25)

Date: _____	Class: 1	Div: A/B/C	Roll No:_____	Sub: Maths
Name: _____			Worksheet: 1 CT-2	

Ch-8 MEASUREMENT

i. Arrange the following objects in order by writing.

a)

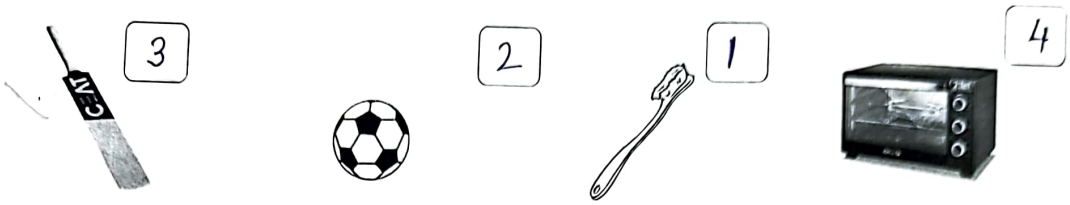

1 for the lightest weight and 4 for the heaviest weight.

b)

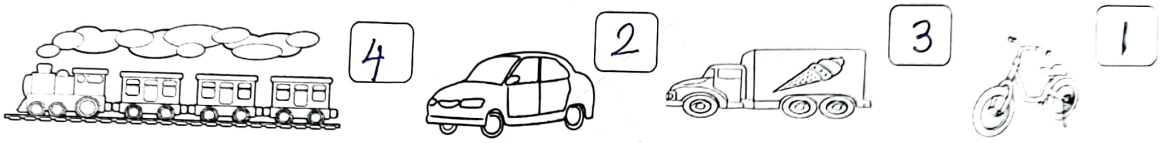

1 for the smallest length and 4 for the longest length.

c)

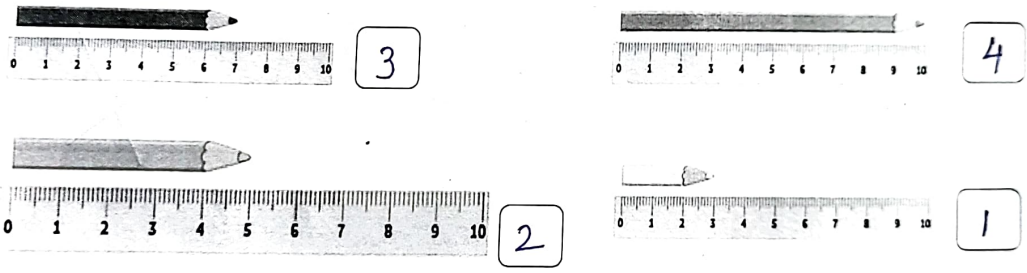

1 for the smallest length and 4 for the longest length.

d)

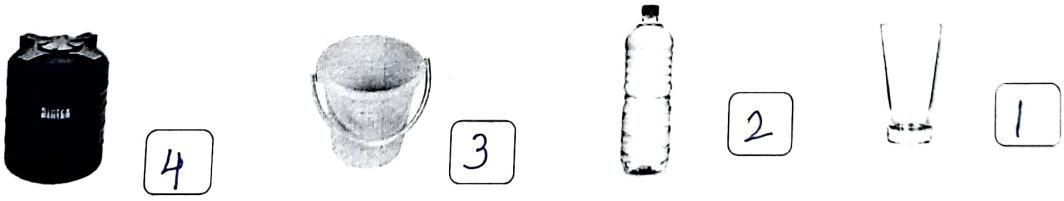

1 for the least capacity and 4 for the most capacity.

ii.

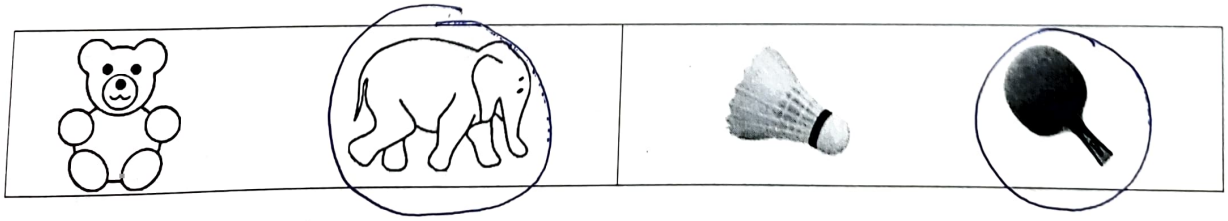

Circle the one that weighs more in the following:

iii.

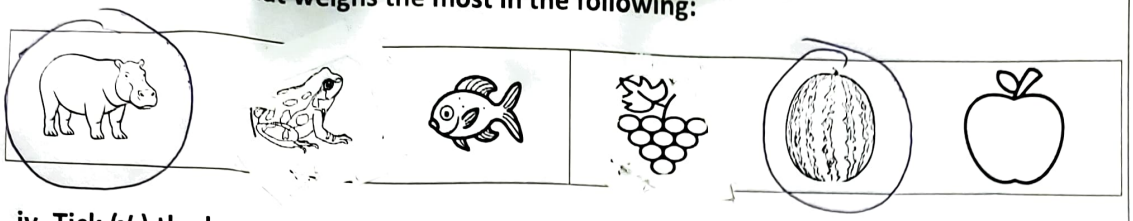

Circle the one that weighs the most in the following:

iv.

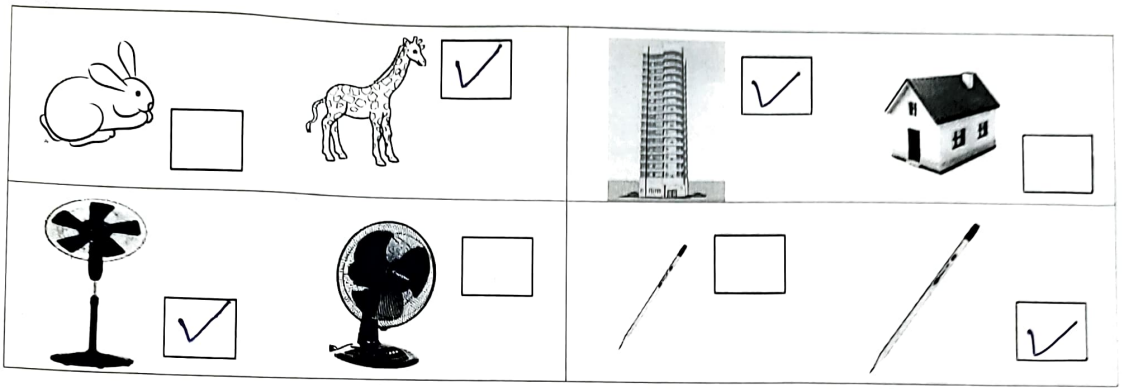

Tick (V) the longer or taller one in the following:

v.

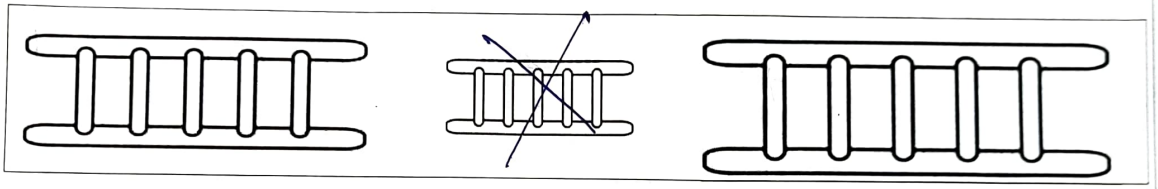

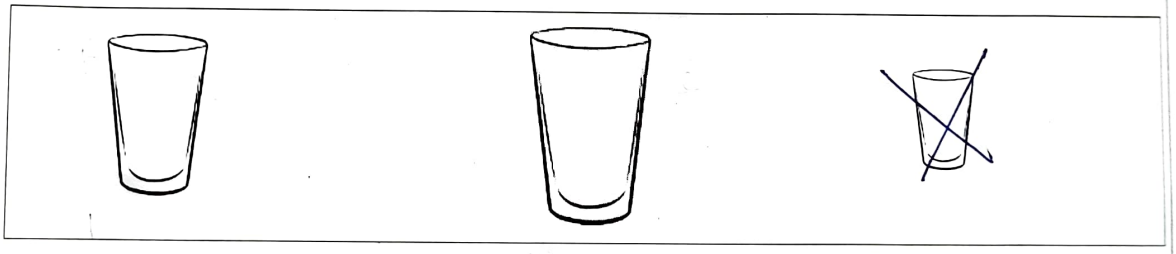

Cross (x) the shortest object in the following:

vi. How long are these objects:

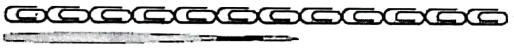

About 7 paper clips.

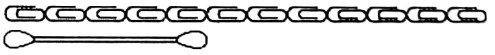

About 5 paper clips.

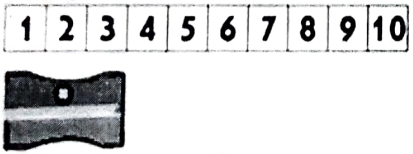

Sharpener is 3 c.m

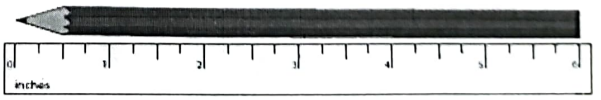

Pencil is 6 c.m